AZAAN INTERNATIONAL SCHOOL

Grade - II A / B / C **Activity Sheet- XIII** **Subject-E.V.S**

Name: _____**Class:** _____ **Sec:** _____

LESSON NO:13. OUR ENVIRONMENT.

I. Choose the Correct Answer.

1. Everything that surrounds us forms our ___? ( )

   a) Building b) Substances c) Environment

2. We should throw garbage in __? ( )

   a) Room b) Water c) Dustbin

3. Using less paper will _____ our environment ( )

   a) Save. b) tree c) Car

4. Our environment consists of _____? ( )

   a) Living & Non living things b) Waste c) Healthy
   b)

II. Circle the ways from which we can "SAVE" our environment.

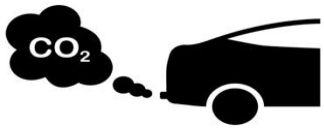

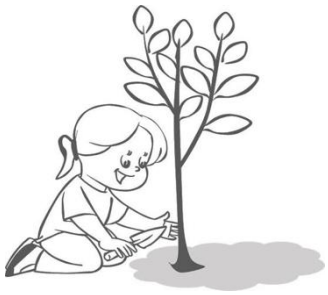

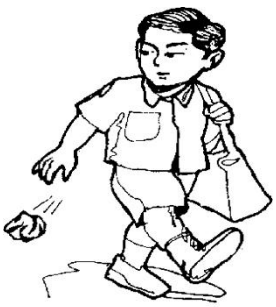

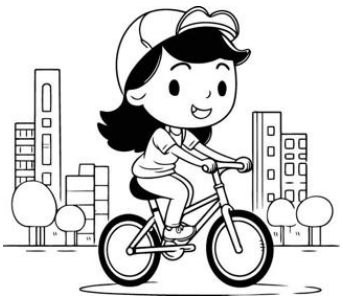

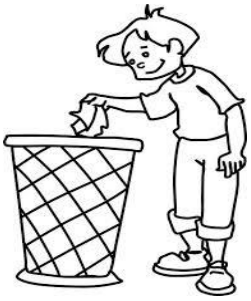

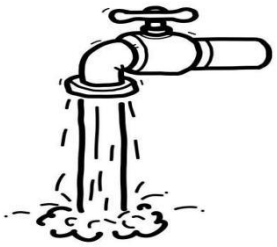

III. Draw and label any two land forms and two water sources.

AZAAN INTERNATIONAL SCHOOL

Grade - II A / B / C **Activity Sheet- XIV** **Subject-E.V.S**

Name: _____**Class:** _____ **Sec:** _____

LESSON NO:14. WAYS WE COMMUNICATE.

I. Fill in the blanks using the given words.

[Internet Newspaper Mobile Letter Walking]

1. _____ takes time to reach by post.

2. We can talk to people anytime anywhere using a _____ phone.

3. A _____ is the cheapest means of communication.

4. A computer helps us to connect and communicate with people in the world through_____

5. We should not speak on the phone while _____on the road.

II.

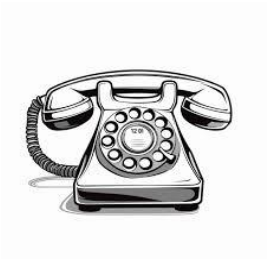

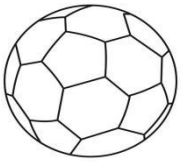

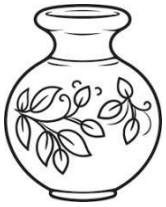

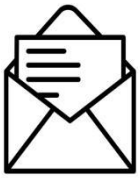

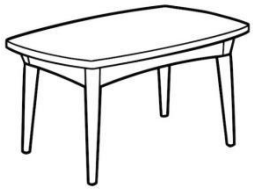

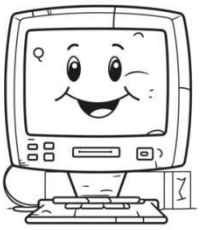

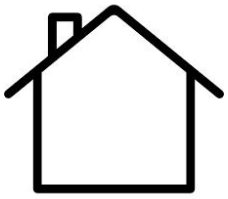

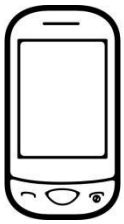

Circle the means of Communication.

III. Draw any two means of communication and name them.

IV.

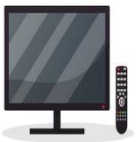

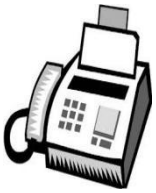

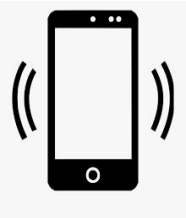

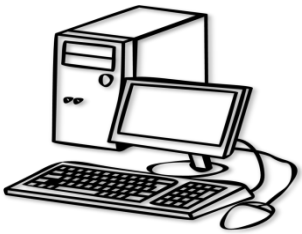

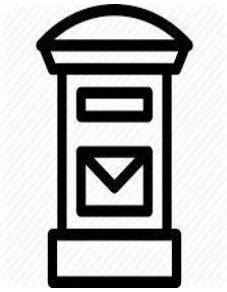

Match the following.

1. Fax machine

2. Television

3. Computer

4. Mobile phone

5. Letterbox

V. Write true or false.

1. Postman collects the letters from the letter box [ ]

2. Newspaper is the fastest means of transport. [ ]

3. We can send letters to others by internet. [ ]

4. We should use means of communication wisely. [ ]

5. We can find lot of information on internet. [ ]

AZAAN INTERNATIONAL SCHOOL

Grade - II A / B / C **Activity Sheet- XV** **Subject-E.V.S**

Name: _____ **Class:** _____ **Sec:** _____

LESSON NO: 15. TIME AND DIRECTIONS

I. Label the parts of the day.

1. 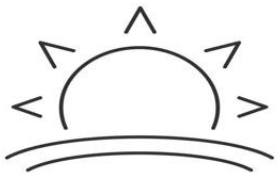 _____

2. 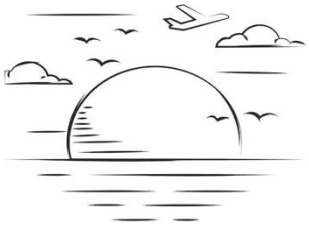 _____

2. 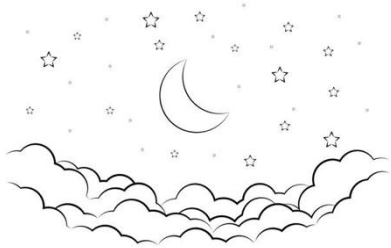 _____

II. Write 'T' for True and 'F' for False statements.

1. A clock tells us about directions [ ]

2. There are 365 days in a year. [ ]

3. North is on the top of the map. [ ]

4. There are 7 days in a week. [ ]

5. The day after today is tomorrow. [ ]

III. Draw a neat clock and label the hands it.

IV. Draw a line to match the clocks on the left to its words.

1. 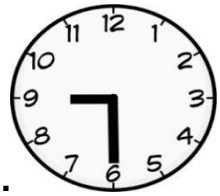

A.Its half past ten.

2. 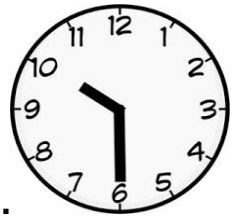

B. Its half past five.

3. 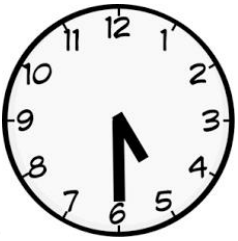

C. Its half past five.